SNS COLLEGE OF TECHNOLOGY

Coimbatore-35
An Autonomous Institution

Accredited by NBA – AICTE and Accredited by NAAC – UGC with 'A+' Grade
Approved by AICTE, New Delhi & Affiliated to Anna University, Chennai

DEPARTMENT OF ELECTRONICS & COMMUNICATION ENGINEERING

19ECT302 – TRANSMISSION LINES AND ANTENNAS

III YEAR/ V SEMESTER

UNIT 1 – TRANSMISSION LINE THEORY

TOPIC– SMITH CHART AND ITS APPLICATIONS

HOW TO FIND THE PARAMETERS OF A TRANSMISSION LINE?

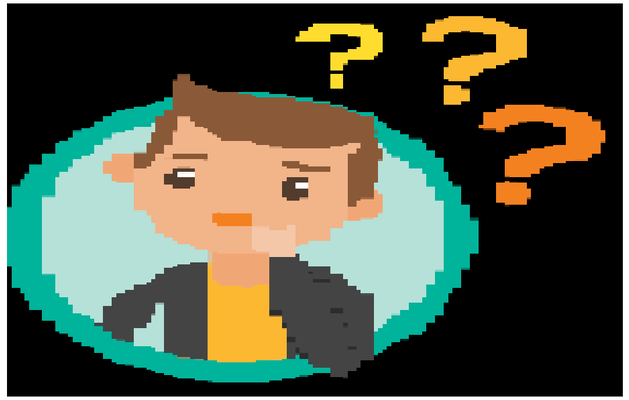

Disadvantages of numerical calculations

Difficult to use formulas

Difficult to do calculations

Takes lot of time to compute

SOLUTION

1. The tool must be easy to use without tedious calculations

2. Time consuming

CARTESIAN CIRCLE DIAGRAM

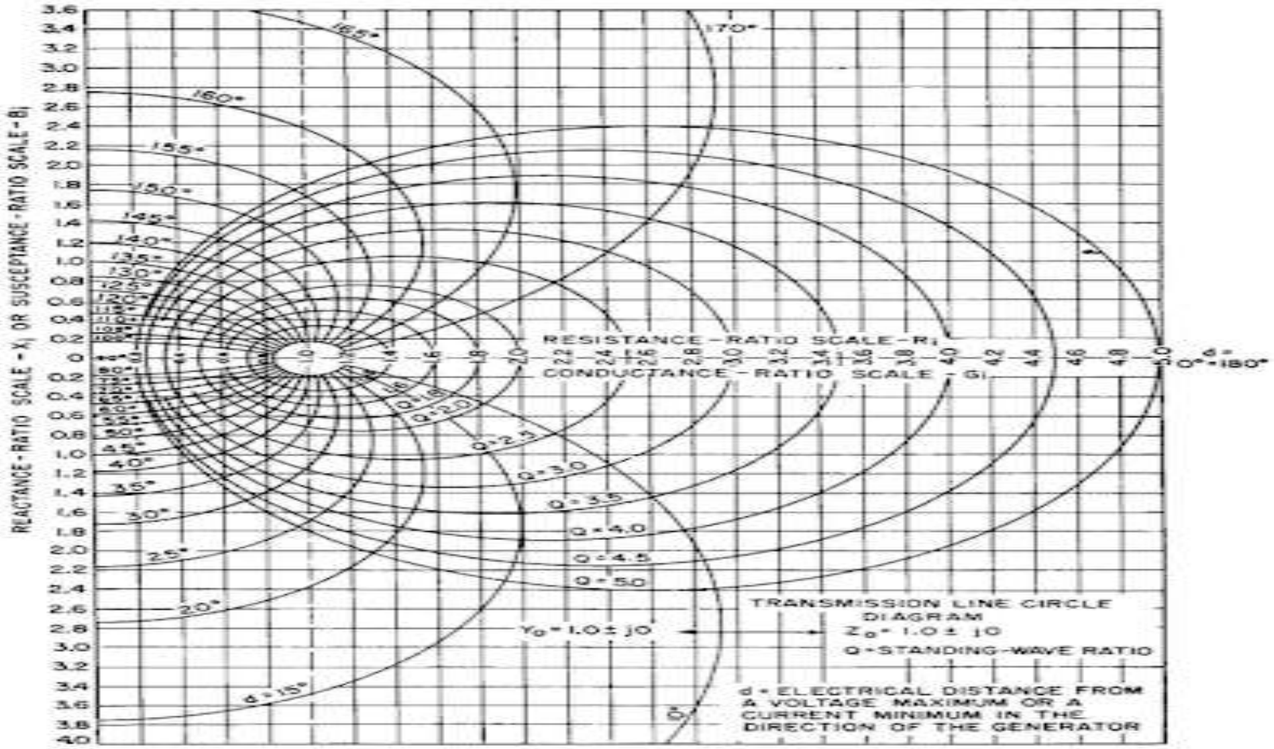

- The range of Impedance or admittance values are limited.
- The interpolation of constant S circles and Constant βs circles on the chart is difficult and inaccurate

THE SMITH CHART – A TRANSMISSION LINE CALCULATOR

- Overcome the drawbacks in the Cartesian circle diagram
- Developed by P H Smith in 1939.
- Graphical tool for use with transmission line circuits and microwave circuit elements.
- Only lossless transmission line will be considered
- Obtained from the reflection coefficient equation

$$K \angle \phi - 2\beta s = U + jV$$

CONSTANT R CIRCLES

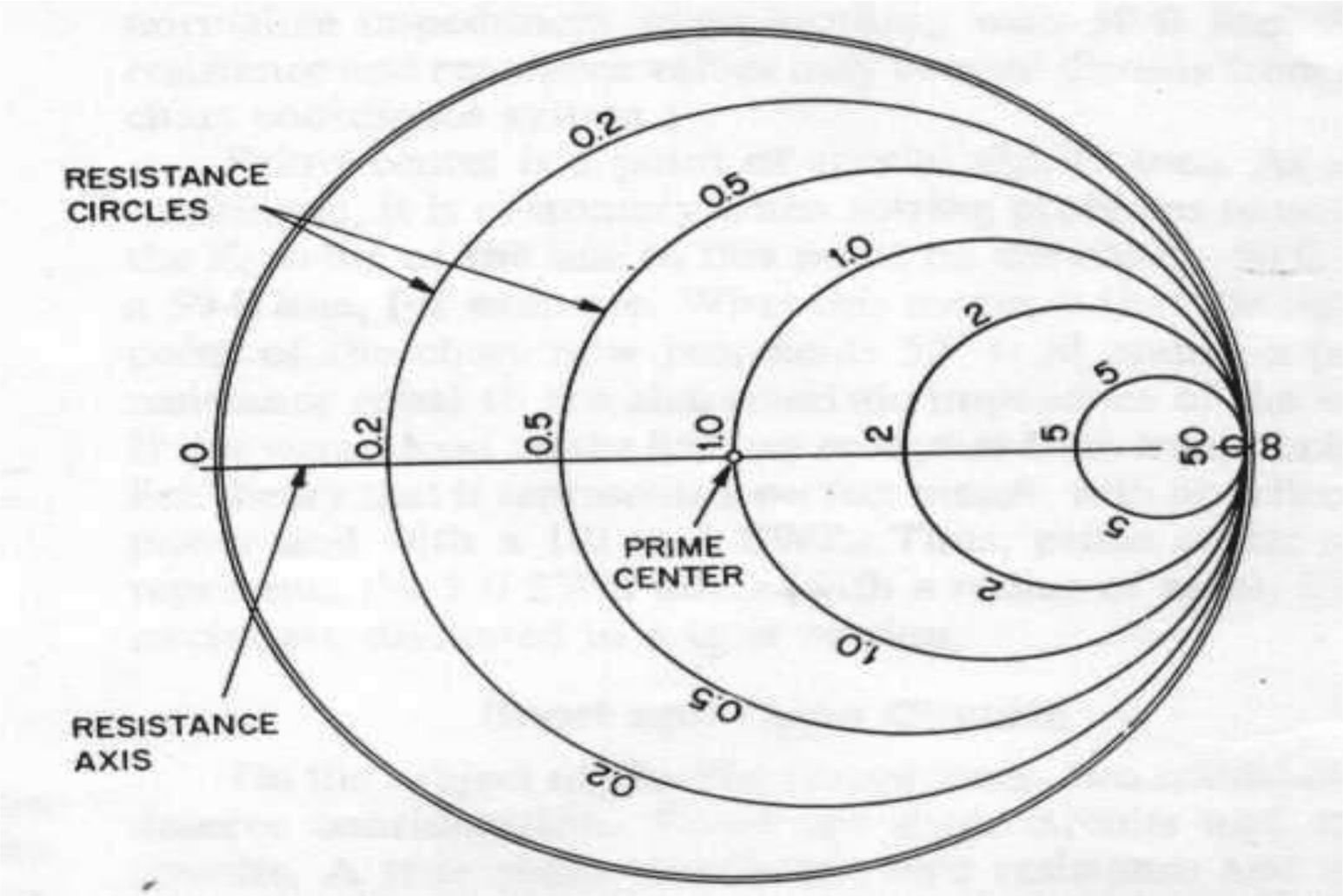

CONSTANT X CIRCLES

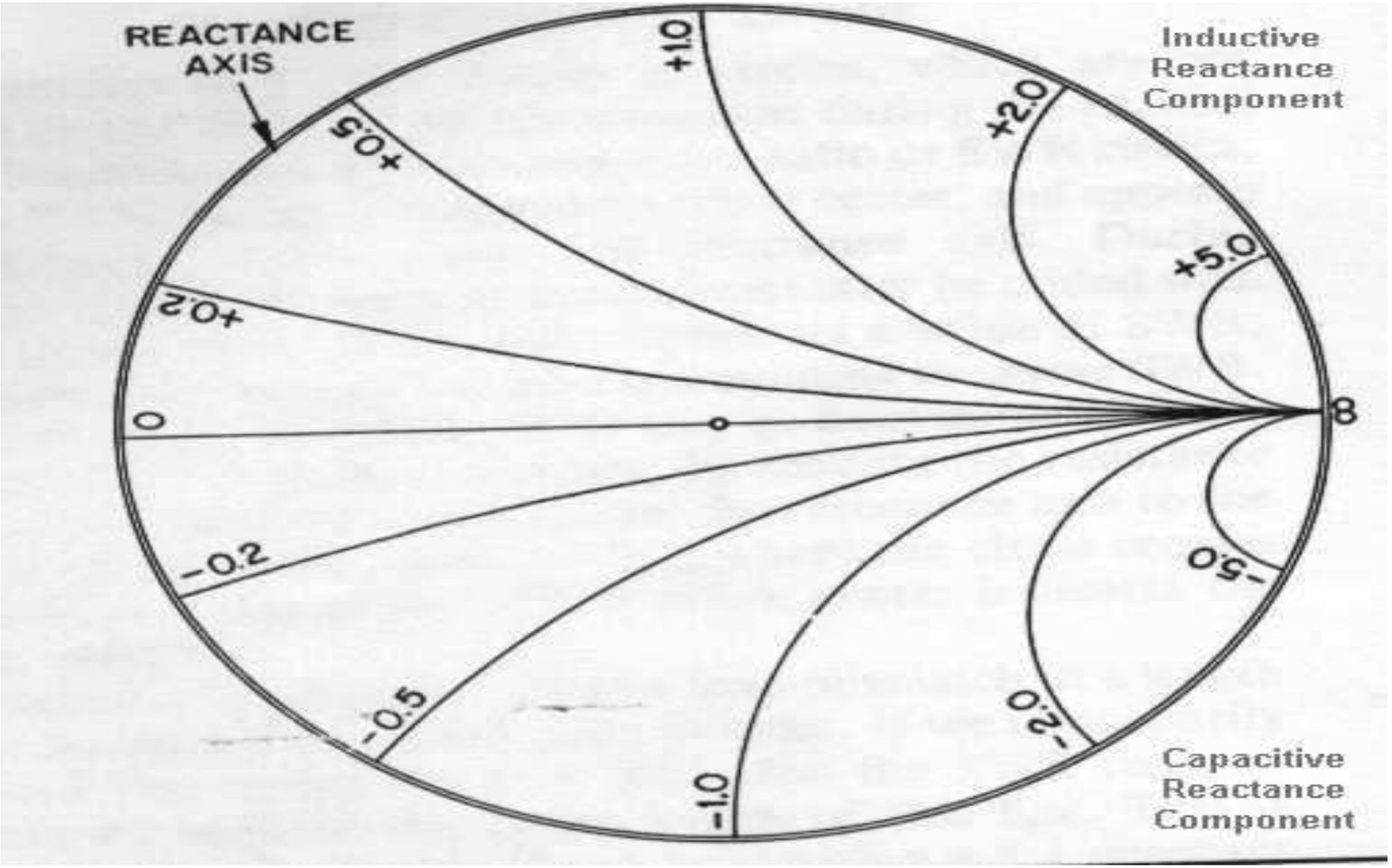

SMITH CHART

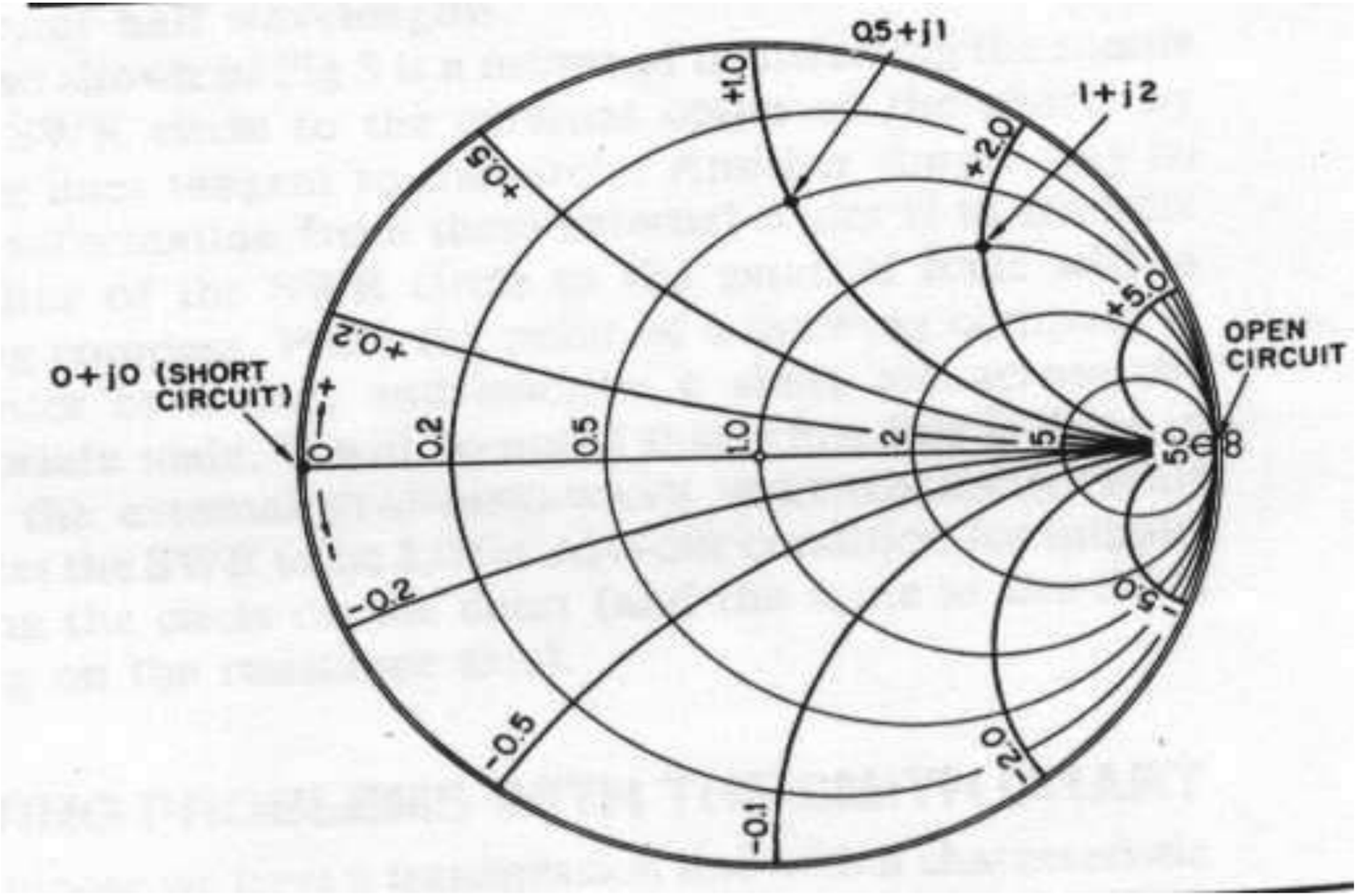
0.5+j1
1+j2
0+j0 (SHORT CIRCUIT)
OPEN CIRCUIT
+1.0
+2.0
+5.0
+0.5
+0.2
0.2
0.5
1.0
2
5
5.0
∞
-0.2
-0.5
-0.1
-2.0
-5.0

THE SMITH CHART

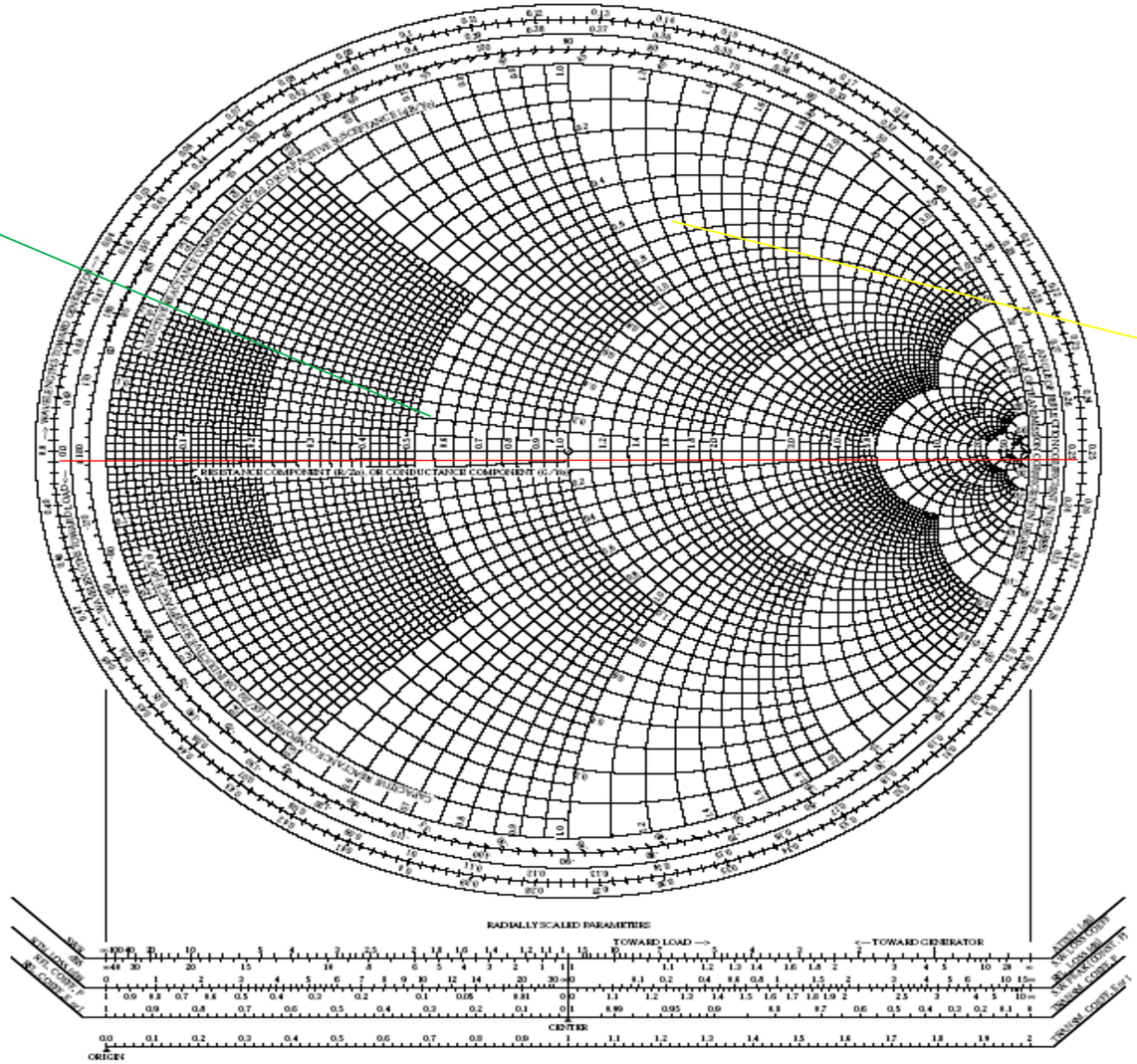

Real Impedance axis

Imaginary Impedance Circles

THE SMITH CHART

Distance along the transmission lines (λ)

Angle of K (Deg)

X_L & Xc

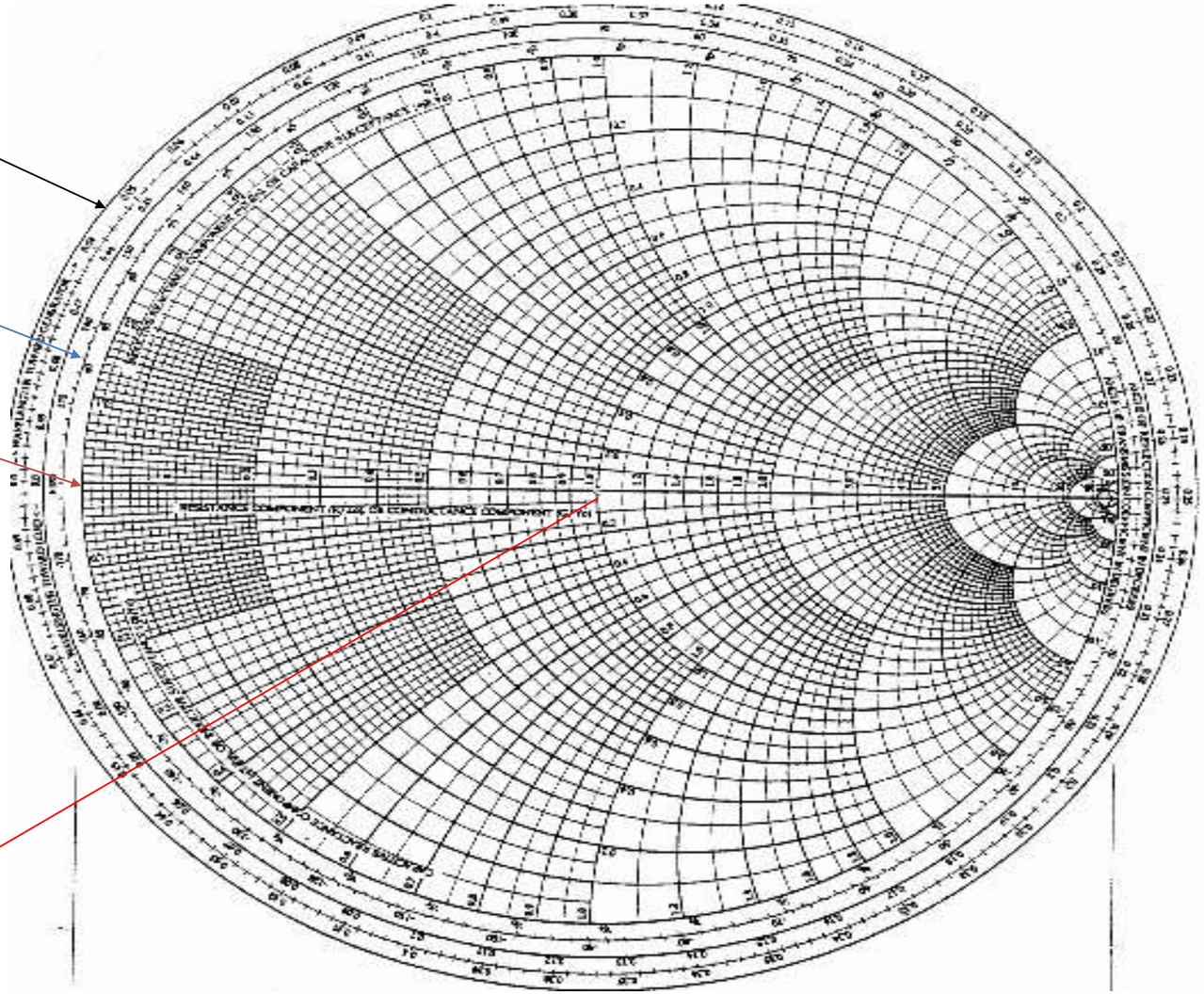

Centre of the Chart 1+j0

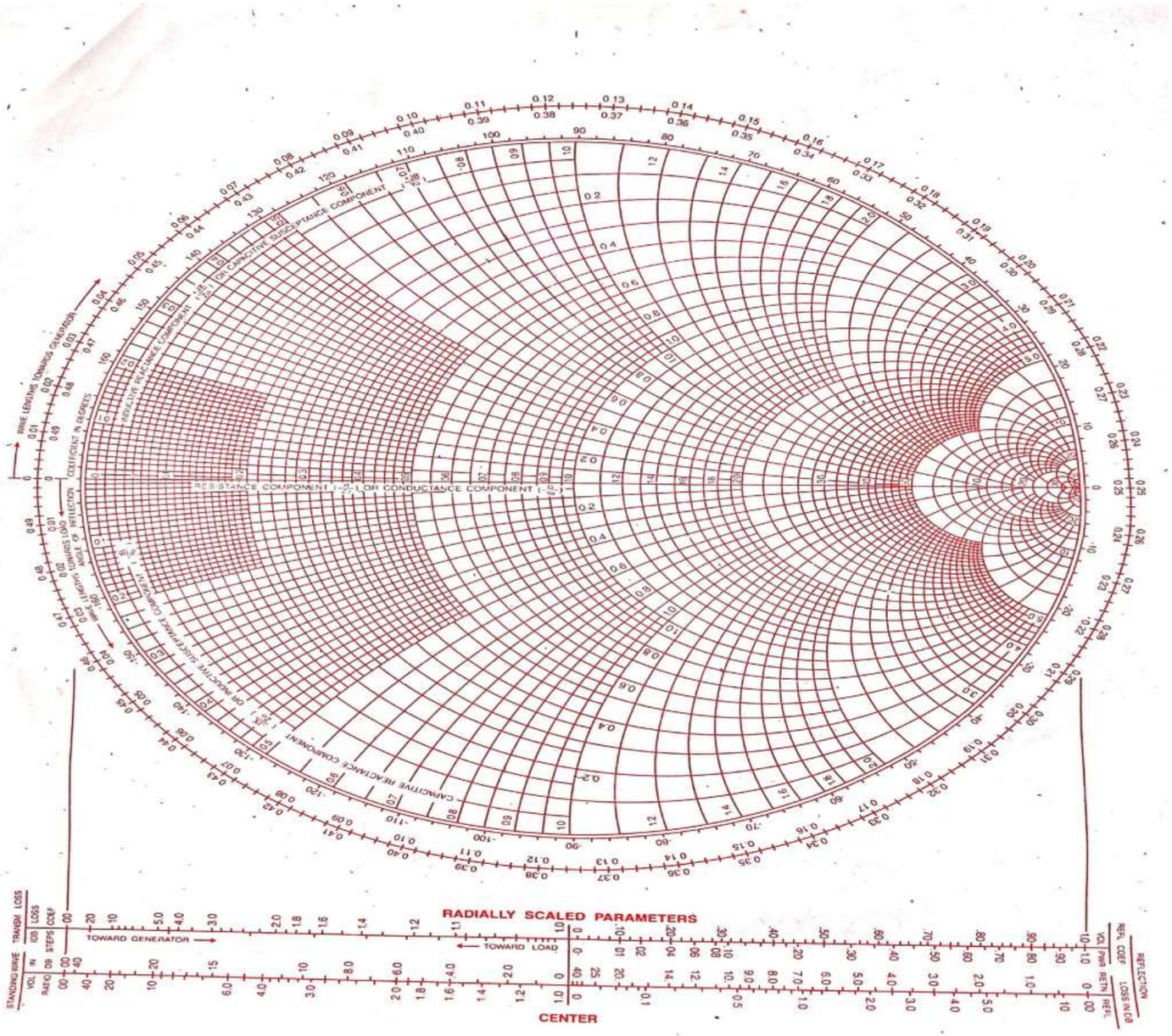
RADIALLY SCALED PARAMETERS
TOWARD GENERATOR
TOWARD LOAD
CENTER

SMITH CHART

THE SMITH CHART

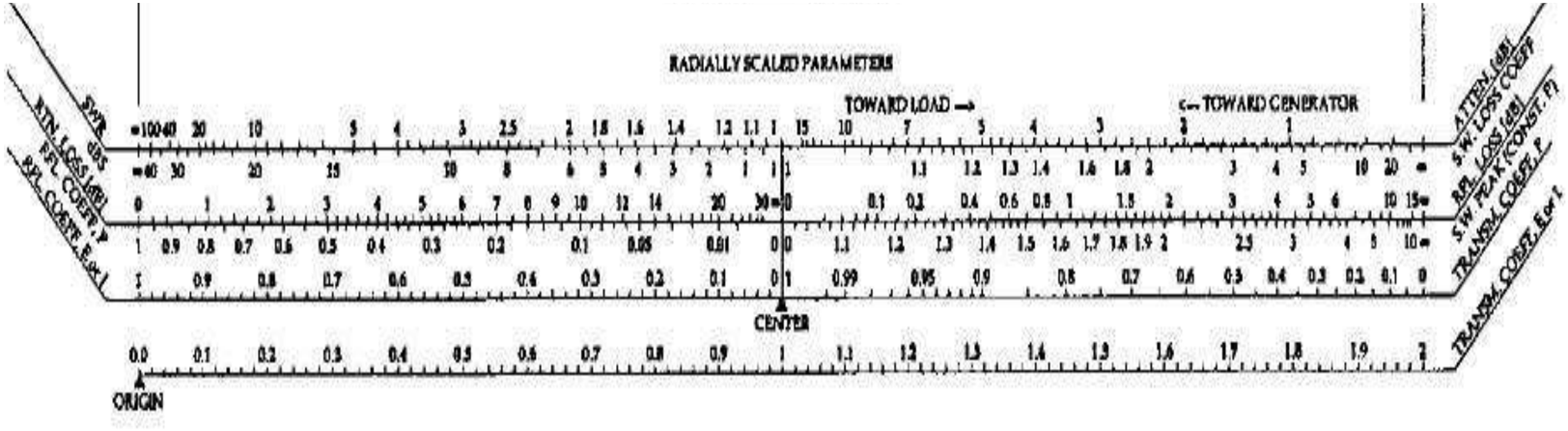

Below the Smith chart there is a scale for finding magnitude of reflection coefficient.

ACTIVITY

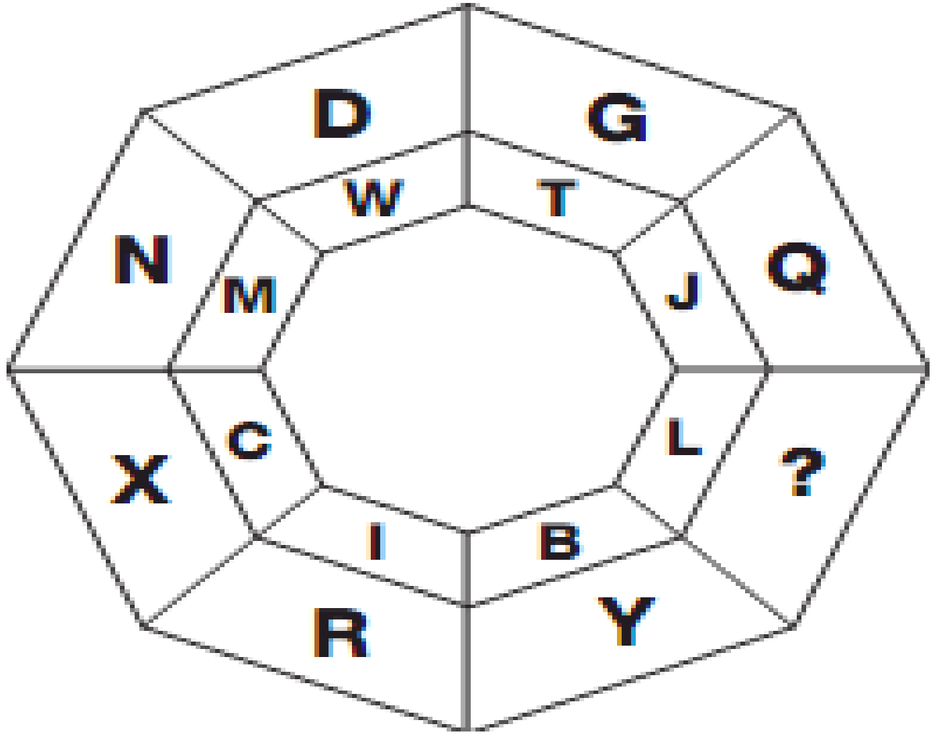

Which letter replaces the question mark?

PROPERTIES

Smith chart can be used as Impedance chart or as admittance charts.

Impedance Chart

- In Smith chart all the Impedances are normalized impedance i.e Z/Ro
- Centre of the Chart – (1,0)
- Real Axis (Horizantal axis) represents resistance or real part of the impedance

PROPERTIES

Cont..

- Imaginary circles represents reactance.
- Upper half imaginary circles - Inductive reactance
- lower half imaginary circles - capacitive reactance
- In smith chart there are three concentric external circles
- Innermost circle – on the inside of circle are graduations of inductive and capacitive reactance
- Second circle – angle of reflection coefficient in degrees

PROPERTIES

Cont..

•Third circle – graduations represents distances along the transmission lines in wavelengths. Total length of the Chart is 0.5 λ

- Clockwise motion – wavelengths towards the generator

Anticlockwise direction – wavelengths towards load.

•Vmax – right side of the chart (Infinite impedance or open circuit condition)

•Vmin – left side of the chart (zero impedance or short circuit condition)

APPLICATIONS

Smith chart is used to find

- Magnitude and angle of reflection co efficients
- VSWR
- Unknown load impedance & admittance
- Unknown input impedance & admittance
- Vmax & Vmin &
- Also useful in stub matching

APPLICATIONS OF SMITH CHART

- Consider a 20 m long lossless transmission line with the characteristic impedance of 50 Ω operating at 2 MHz. If the line is terminated by an impedance 60+j40 Ω, calculate reflection coefficient k, standing wave ratio S and input impedance of the transmission line. Velocity of the line is 0.6c.

- **Given**

  $l = 20$ m, $Z_0 = 50\ \Omega$, $f = 2X10^6$ Hz, $V = 0.6c$ & $Z_L = 60+j40\ \Omega$

  Find K, S & Zs

APPLICATIONS OF SMITH CHART

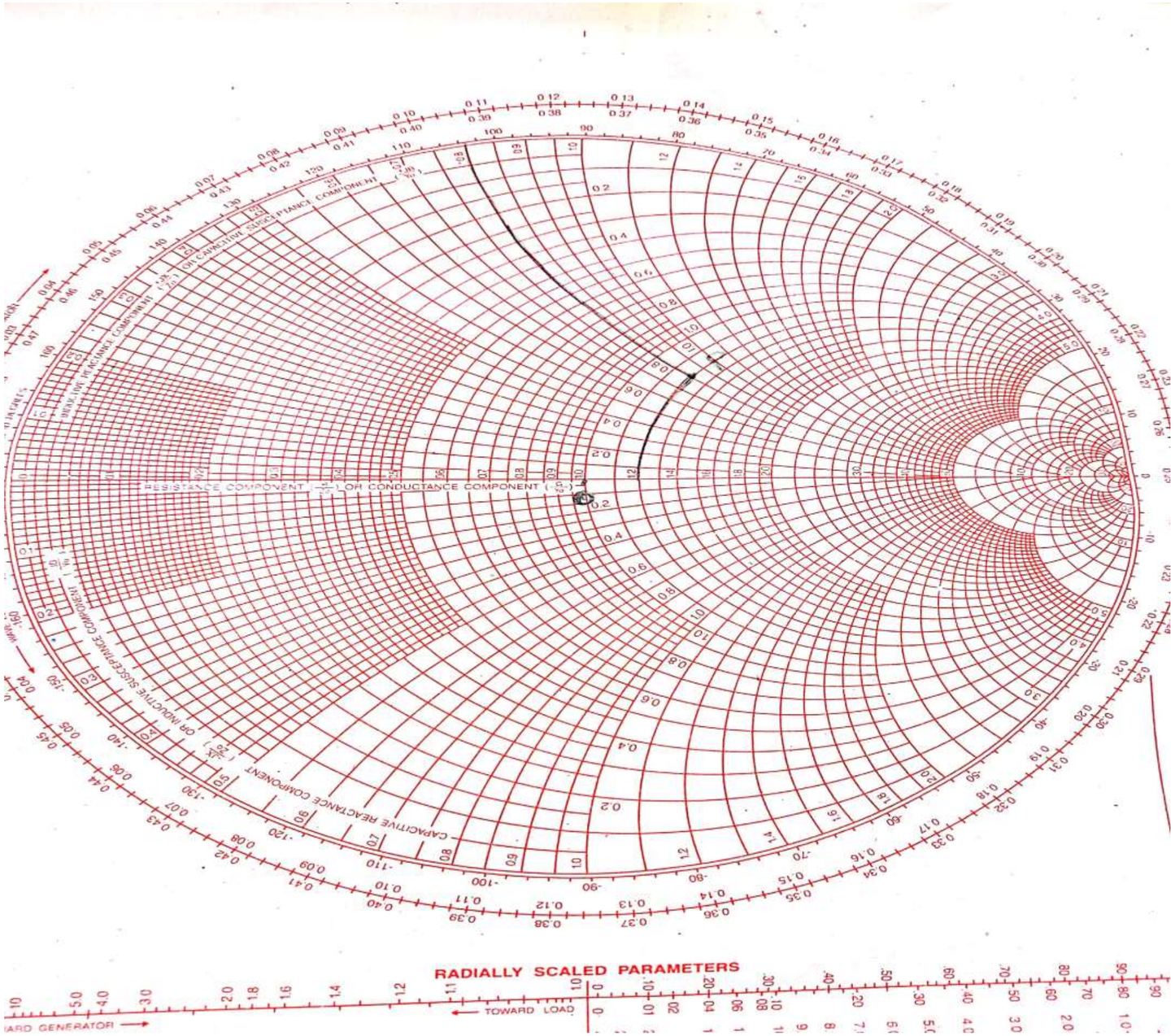

- **Step 1 – Finding normalized load impedance**

$$\frac{Z_L}{Z_0} = \frac{60+j40}{50} = 1.2 + j0.8$$

Locate point P on the Smith chart, where real part is 1.2 and imaginary part is 0.8 meets together

RESISTANCE COMPONENT OR CONDUCTANCE COMPONENT
CAPACITIVE REACTANCE COMPONENT
RADIALLY SCALED PARAMETERS
TOWARD LOAD

APPLICATIONS OF SMITH CHART

- **Step 2 – Finding SWR**

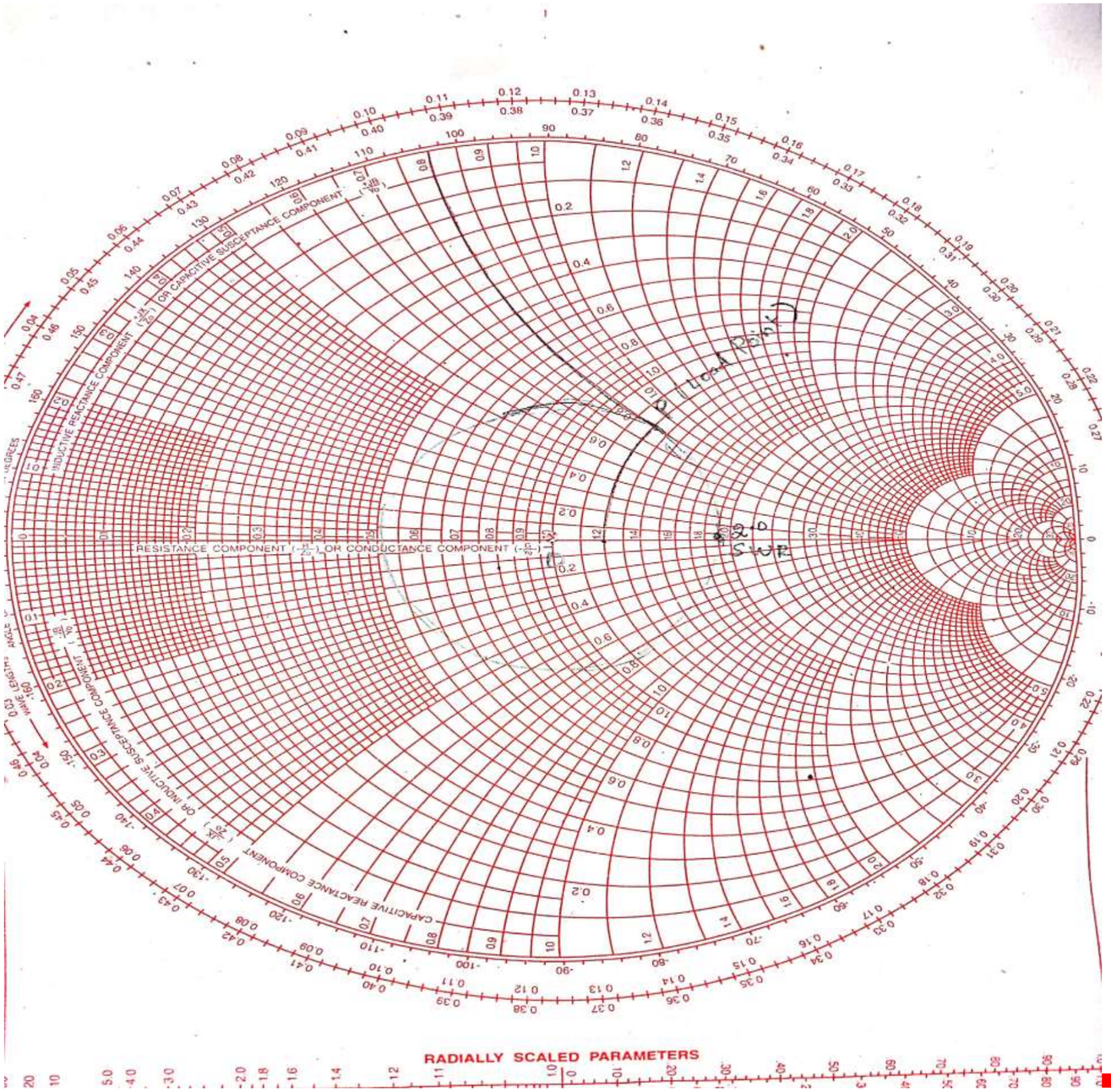

Mark centre of the chart as “O”. SWR is obtained by drawing S circle with the centre of the chart and radius equal to the distance between O & P.

The circle cuts the real axis at right side gives the value of SWR & is 2.1 approximately.

RESISTANCE COMPONENT (R/Zo), OR CONDUCTANCE COMPONENT (G/Yo)
INDUCTIVE REACTANCE COMPONENT (+jX/Zo), OR CAPACITIVE SUSCEPTANCE COMPONENT (+jB/Yo)
CAPACITIVE REACTANCE COMPONENT (-jX/Zo), OR INDUCTIVE SUSCEPTANCE COMPONENT (-jB/Yo)
RADIALLY SCALED PARAMETERS

APPLICATIONS OF SMITH CHART

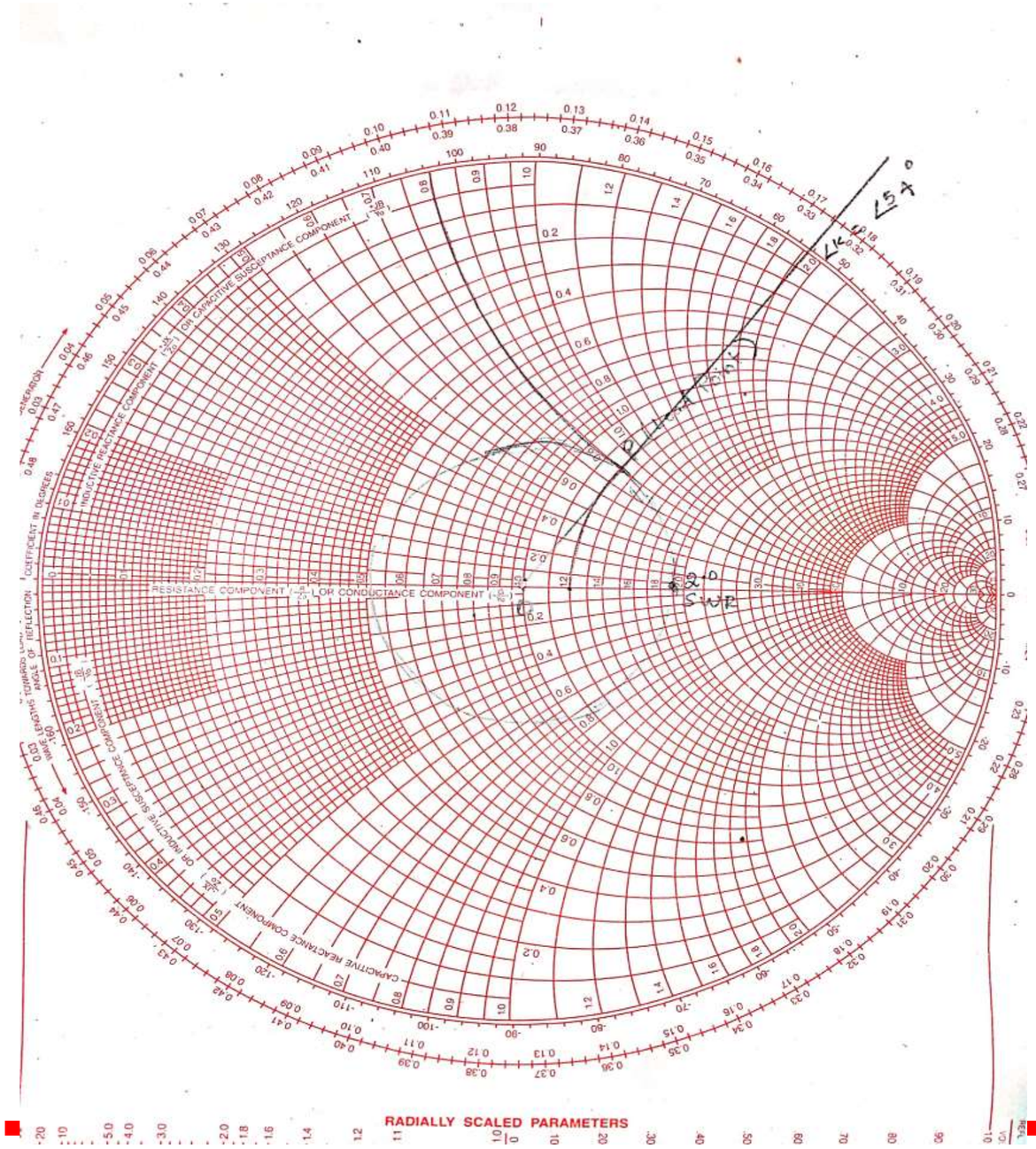

- **Step 3 – Angle of reflection coefficient K**

To find the angle of K, extend the line OP to the outer rim of the chart. The point at which the line cuts the outer rim (second concentric circle) gives the angle of K in degrees.

$\angle K = \angle 54°$ approx.

RESISTANCE COMPONENT (R/Zo), OR CONDUCTANCE COMPONENT (G/Yo)
INDUCTIVE REACTANCE COMPONENT (+jX/Zo), OR CAPACITIVE SUSCEPTANCE COMPONENT (+jB/Yo)
CAPACITIVE REACTANCE COMPONENT (-jX/Zo), OR INDUCTIVE SUSCEPTANCE COMPONENT (-jB/Yo)
ANGLE OF REFLECTION COEFFICIENT IN DEGREES
WAVELENGTHS TOWARD GENERATOR
WAVELENGTHS TOWARD LOAD
RADIALLY SCALED PARAMETERS

APPLICATIONS OF SMITH CHART

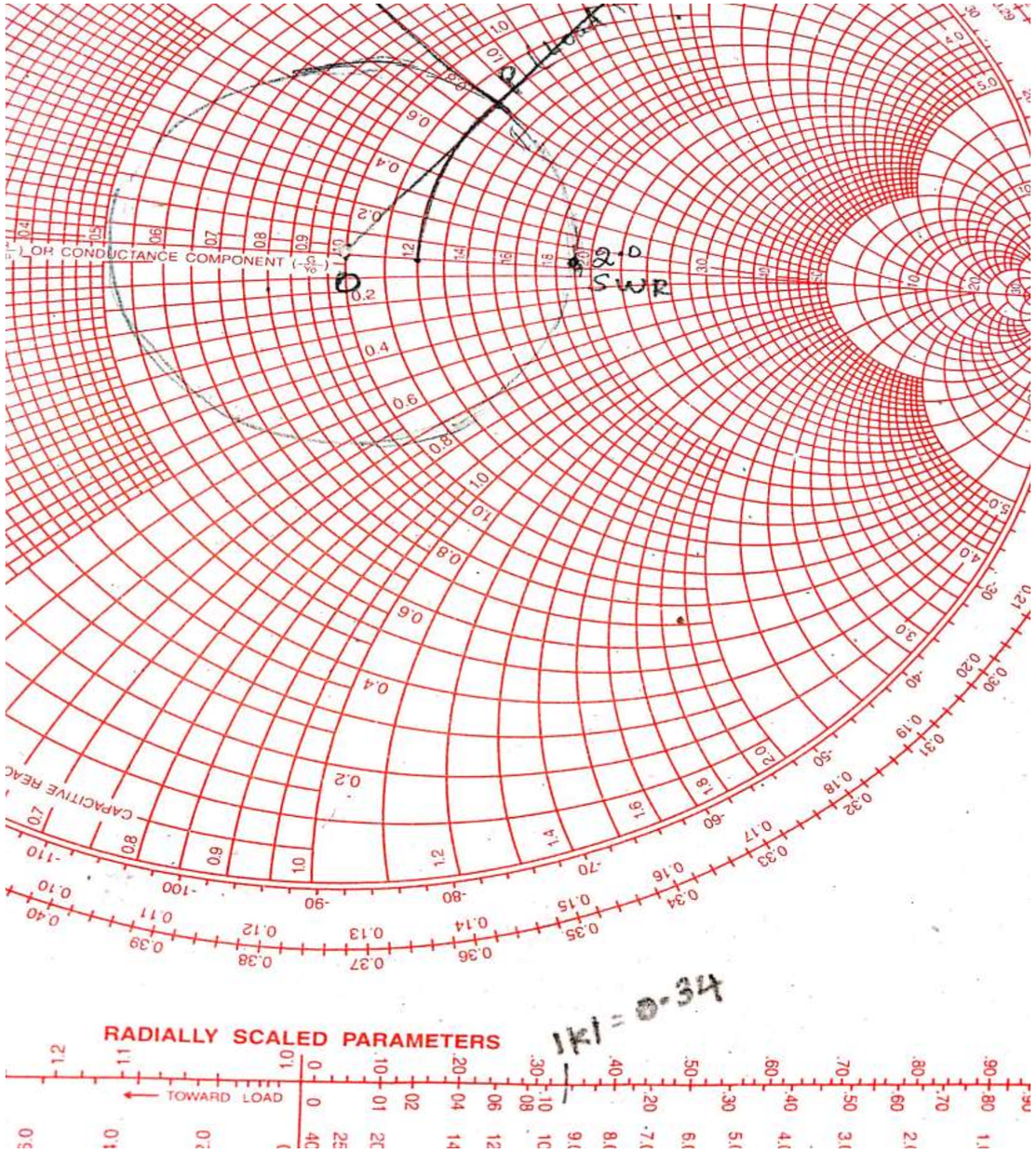

- **Step 4 – Magnitude of reflection coefficient K**

To find magnitude of K, measure the distance between O & P using a compass. The K scale is provided at the bottom of the chart. From the centre draw an arc from the centre of the scale at right side. This gives the magnitude of K.

$|K| = 0.34$

$K = 0.34 \angle 54°$

OR CONDUCTANCE COMPONENT
CAPACITIVE REAC
RADIALLY SCALED PARAMETERS
TOWARD LOAD
2.0
SWR
|K| = 0.34

APPLICATIONS OF SMITH CHART

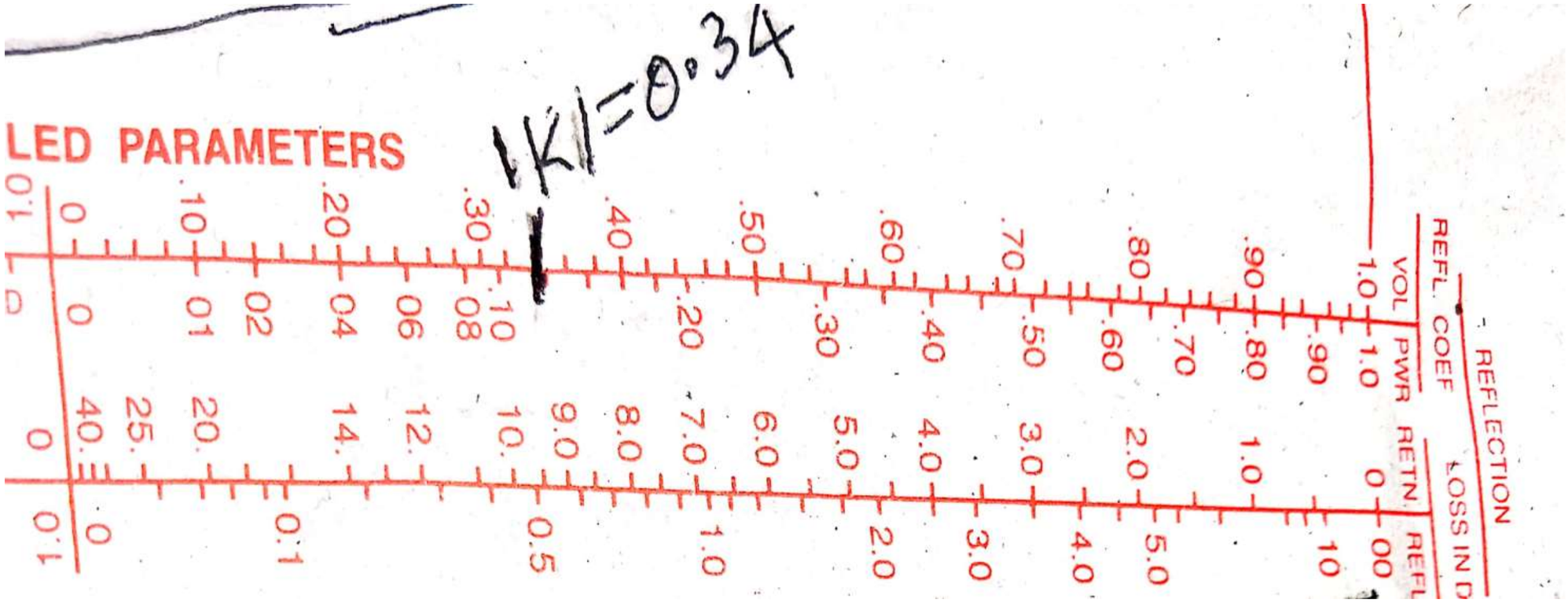

APPLICATIONS OF SMITH CHART

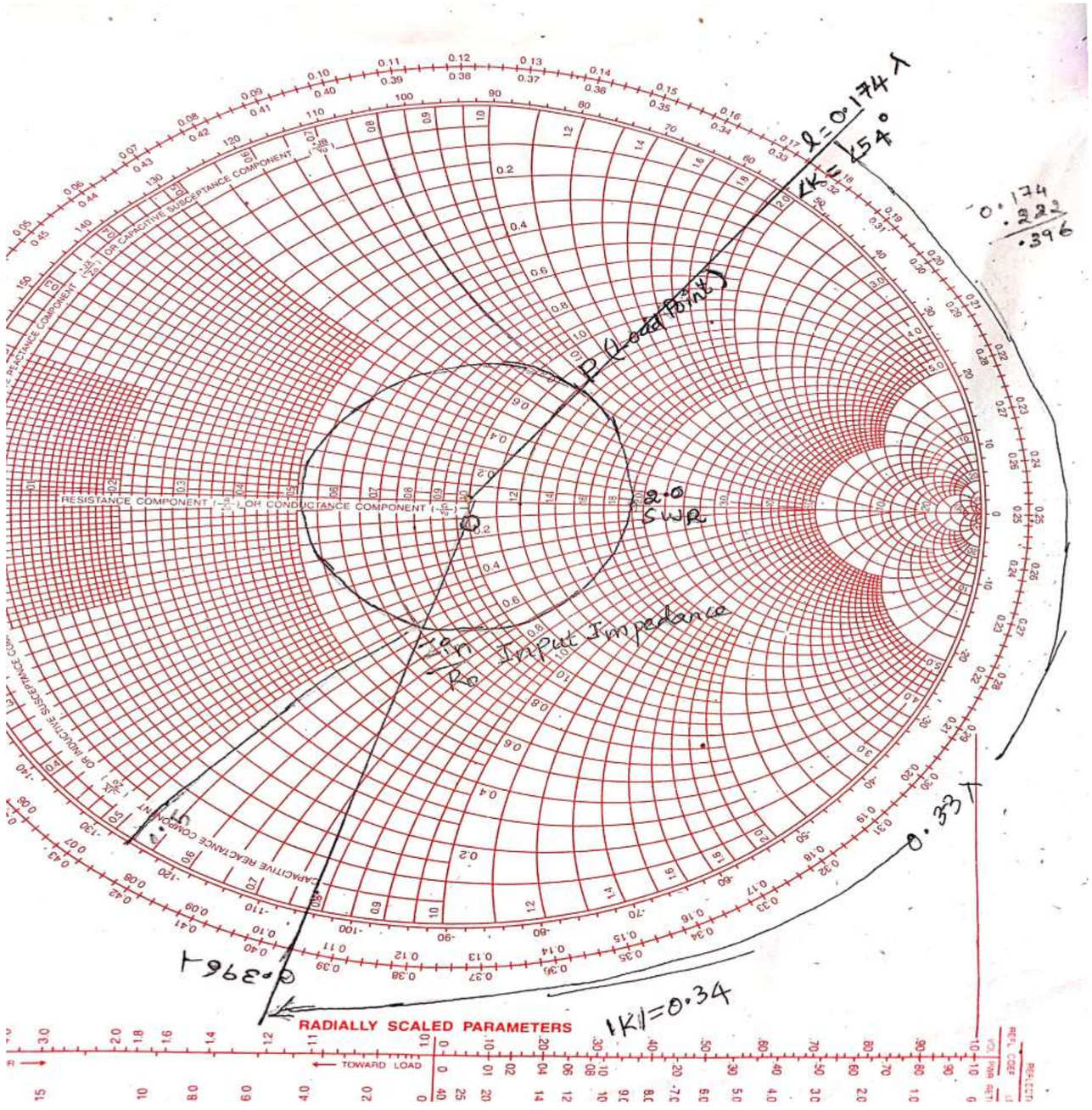

- **Step 5 – Input impedance Zin**

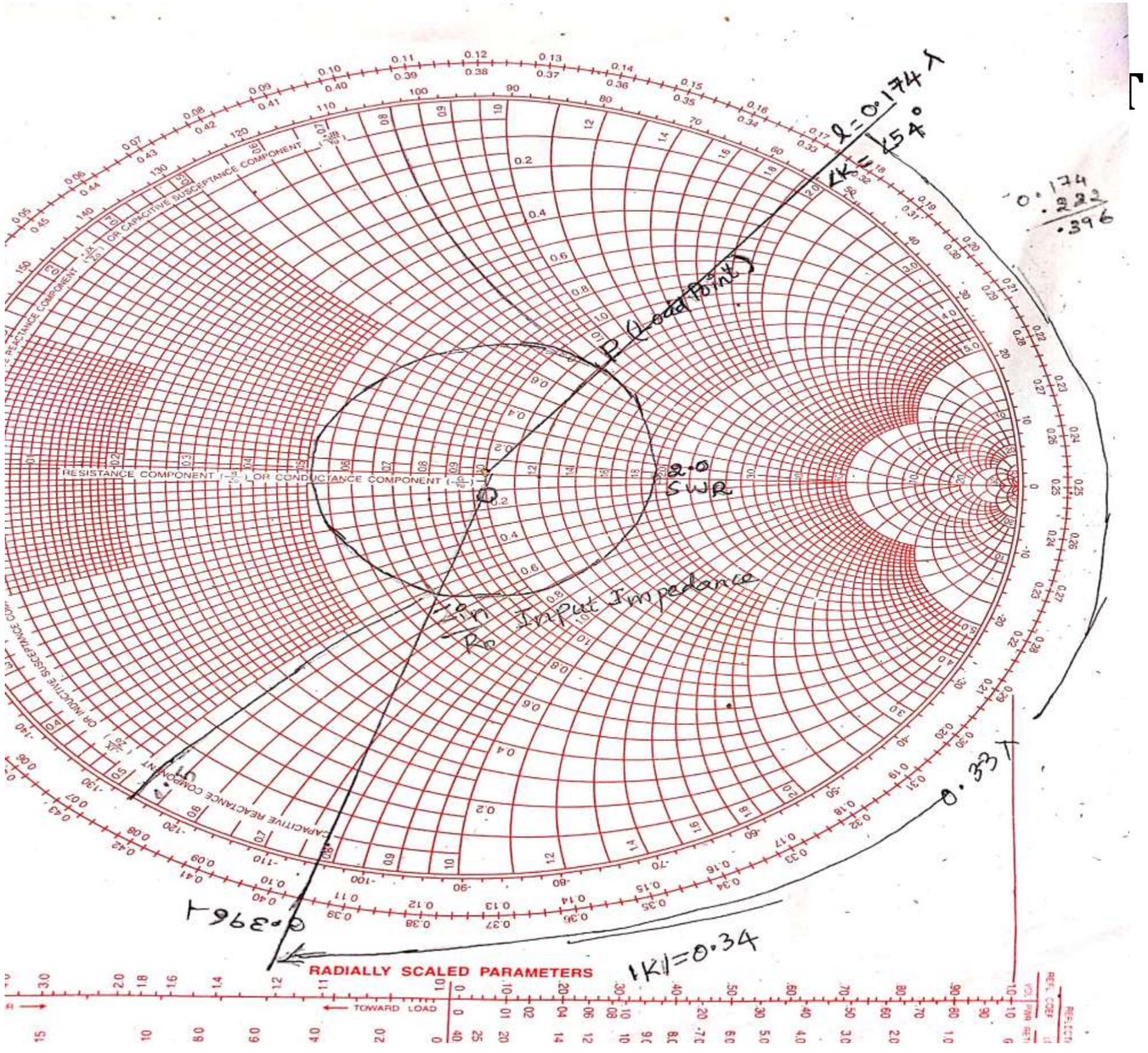

From load impedance move towards generator in clockwise direction for the distance equal to the length of the line (in wavelengths), the input impedance point can be obtained. Find the real and imaginary values.

Given the length of the line l = 20 m

Line length in wave lengths = (l/ λ) = (20/ 90) = 0.222 λ

Wave length λ = v/f = 0.6 x3x10^8 /2 x10^6= 90 m

$$Zin/R_0 = 0.7 - j\,0.52$$

$$Zin = (0.7 - j\,0.52)\,R_0 = (0.7 - j\,0.52)\,50$$

$$= 35 - j26\ \Omega$$

RESISTANCE COMPONENT (R/Zo), OR CONDUCTANCE COMPONENT (G/Yo)
OR REACTANCE COMPONENT (X/Zo), OR CAPACITIVE SUSCEPTANCE COMPONENT (B/Yo)
OR INDUCTIVE SUSCEPTANCE COMPONENT (-B/Yo), OR CAPACITIVE REACTANCE COMPONENT (-X/Zo)
RADIALLY SCALED PARAMETERS
TOWARD LOAD
l = 0.174 λ
∠K = 54°
P (Load Point)
2.0 SWR
Zin / Ro
Input Impedance
0.33 λ
0.396 λ
|K| = 0.34
0.174
.222
.396

RESISTANCE COMPONENT (R/Zo), OR CONDUCTANCE COMPONENT (G/Yo)
RADIALLly SCALED PARAMETERS
TOWARD LOAD
P (Load Point)
2.0 SWR
Input Impedance
|K|=0.34
0.33λ
0.396λ

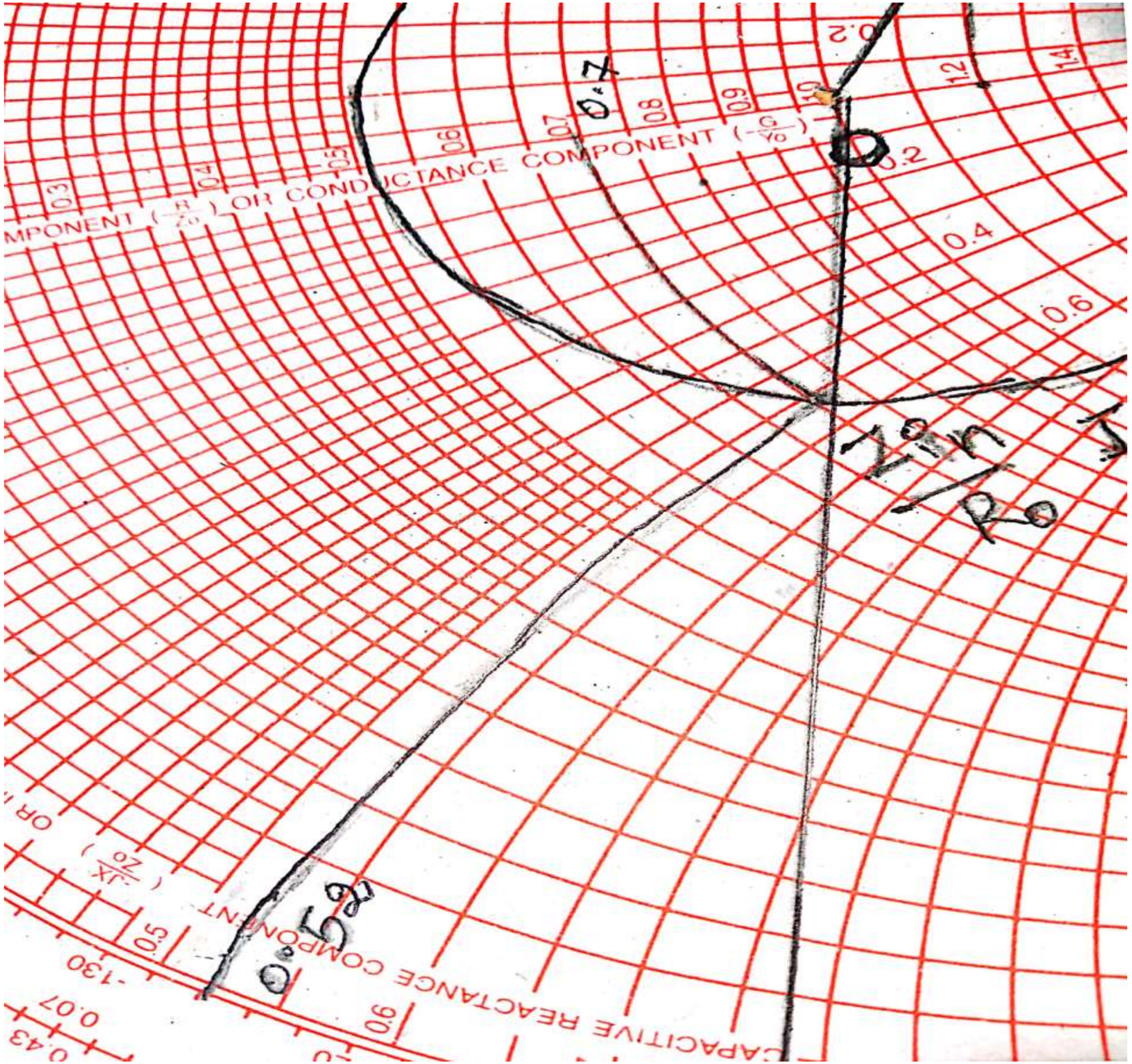
CONDUCTANCE COMPONENT
CAPACITIVE REACTANCE COMPONENT
0.2
0.4
0.6
0.8
1.0
1.2
1.4
0.3
0.4
0.5
0.6
0.7
0.8
0.9
0.5
0.6
0.7
0.43
0.07
-130

APPLICATIONS OF SMITH CHART

- **Step 6 – Impedance to Admittance conversion**

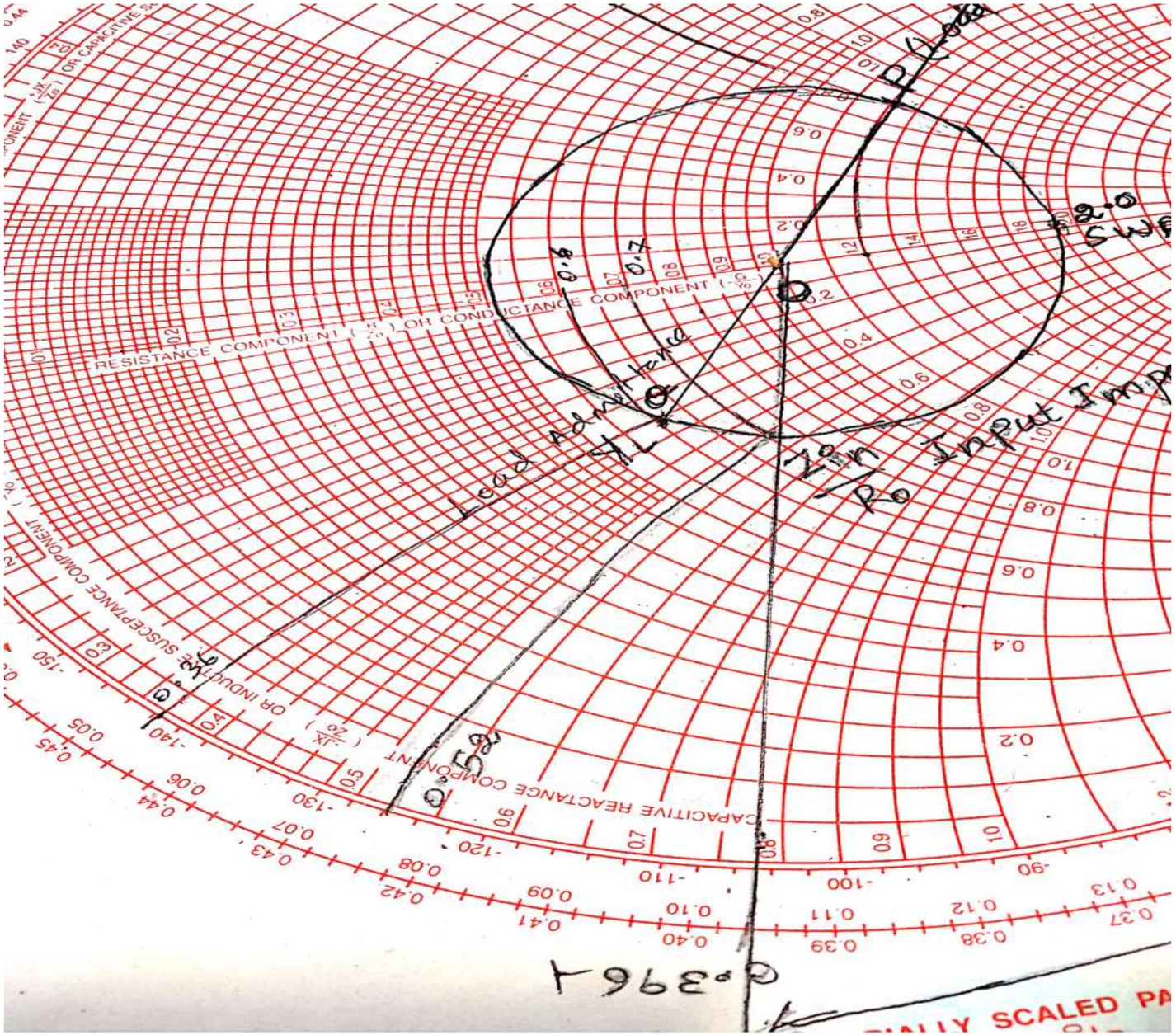

After getting normalized impedance, the diametrically opposite point will give the admittance value.

$$Y_R/G_0 = 0.6 - j\,0.36$$

$$y_R = (0.6 - j\,0.36)\,G_0 = (0.6 - j\,0.36)/\,R_0$$

$$= (0.6 - j\,0.36)/50$$

$$=(0.012 - j\,0.0072)\ \mho$$

RESISTANCE COMPONENT
CONDUCTANCE COMPONENT
CAPACITIVE REACTANCE COMPONENT
INDUCTIVE SUSCEPTANCE COMPONENT
Lead Angle
Input Imp

ASSESSMENT

1.The Smith chart is graphical technique used in the scenario of transmission lines.

State true/false

2. The Smith chart consists of the

a) Constant R and variable X circles b) Variable R and constant X circles

c) Constant R and constant X circles d) Variable R and variable X circles

ASSESSMENT

3. The circles in the Smith chart pass through which point?

a) (0,1) b) (0,-1)

c) (-1,0) d) (1,0)

4. Moving towards the clockwise direction in the Smith chart implies moving

a) Towards generator b) Towards load

c) Towards stub d) Towards waveguide View Answer

REFERENCES

- J.D.Ryder "Networks, Lines and Fields", PHI, New Delhi, 2003
- Raju, "Electromagnetic Field Theory and Transmission Lines", Pearson Education, 2005

THANK YOU